Name: _____

Magnetic Attraction

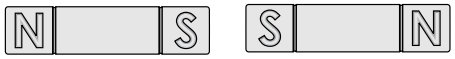

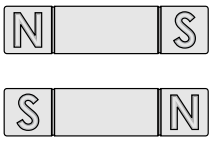

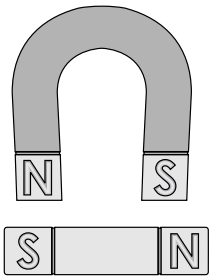

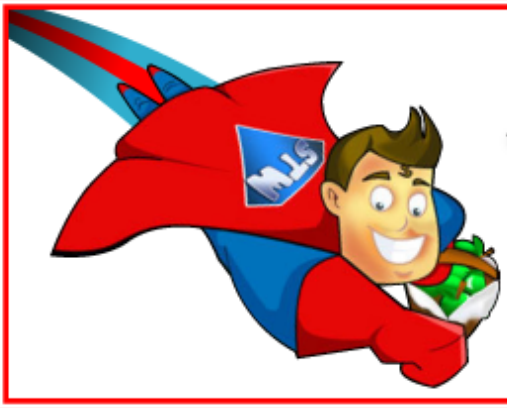

Tell whether each pair of magnets will **attract** or **repel**.

PREVIEW

Please log in or register to download the printable version of this worksheet.

attract repel

attract repel

attract repel

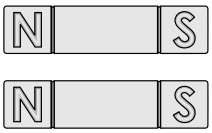

attract repel

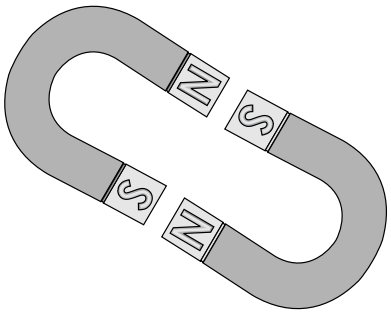

attract repel

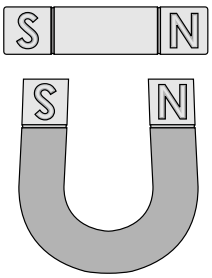

attract repel

ANSWER KEY

Magnetic Attraction

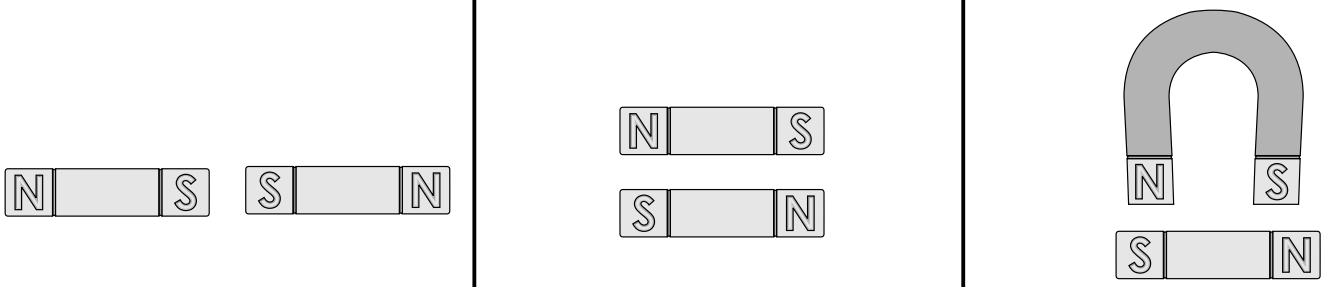

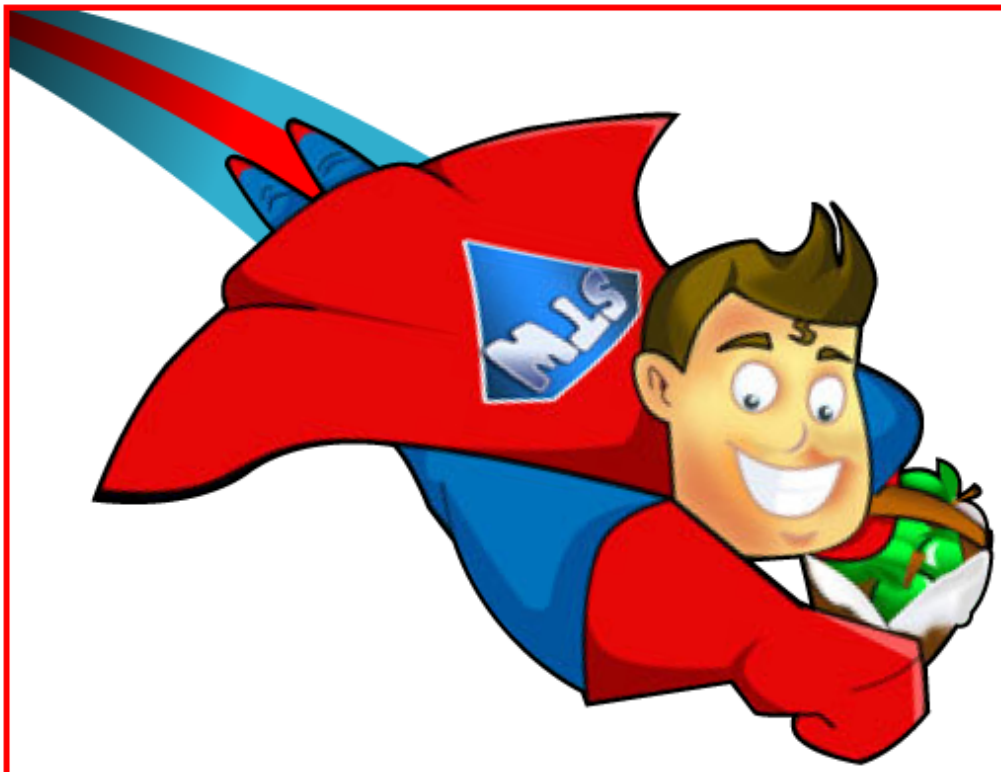

Tell whether each pair of magnets will **attract** or **repel**.

PREVIEW

Please log in or register to download the printable version of this worksheet.